Adventures in Finance with Bull & Bear

BULL & BEAR ACADEMY
COUNTING MONEY

Instructions:
Look at the coins on the left and write the value to the right in the space provided.

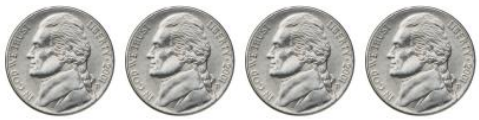

¢

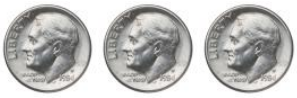

¢

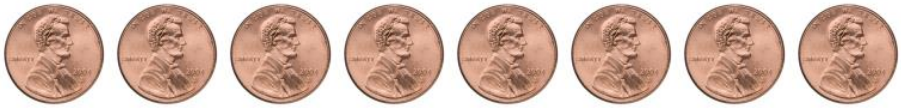

¢

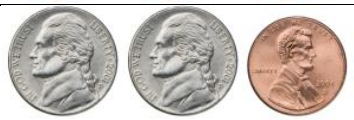

¢

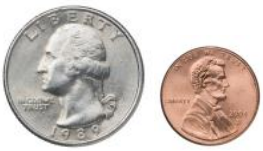

¢

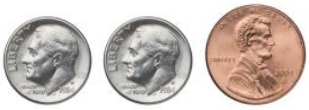

¢

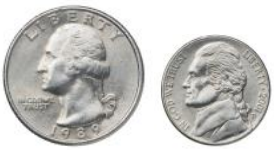

¢

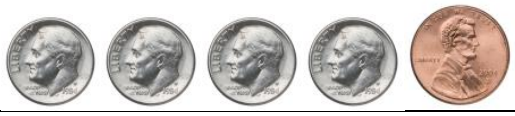

¢

Hint:

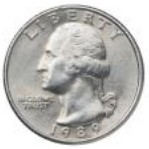

= 25¢

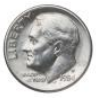

= 10¢

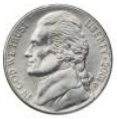

= 5¢

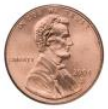

= 1¢